# Homework 4

(Due date: April 11th @ 11:59 pm)

Presentation and clarity are very important! Show your procedure!

## PROBLEM 1 (30 PTS)

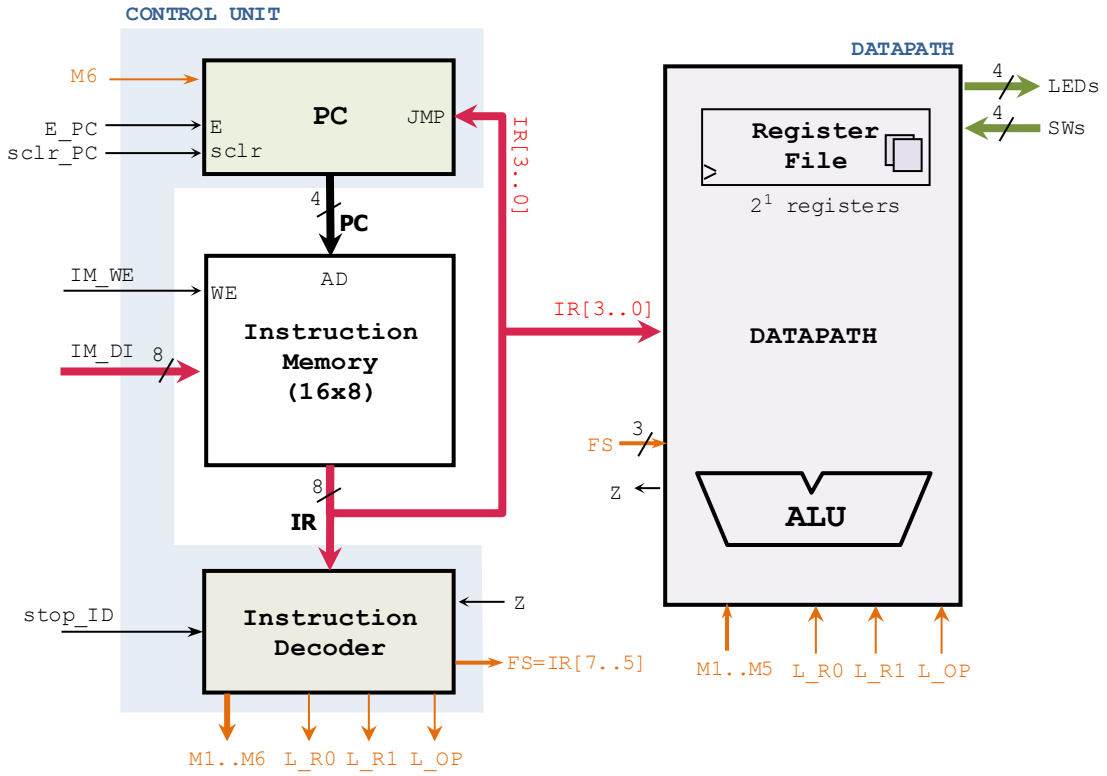

- **"VBC (Very Basic Computer)"**: 2 registers, 16-word Instruction Memory (IM), 8 bits per instruction (see Notes – Unit 6).

✓ Write an assembly program for a counter from 4 to 11: 4, 5, … 11, 4, 5, … The count must be shown on the output register (**OUT**). Use labels to specify any address that an instruction may jump to. You can only have up to 16 instructions.

✓ Provide the contents of the Instruction Memory. If some instruction bits are unused, you can assign 0's.

| Address | Instruction Memory | Assembly Instruction |
|---|---|---|
| 0000 | | |
| 0001 | | |
| 0010 | | |
| 0011 | | |
| 0100 | | |
| 0101 | | |
| 0110 | | |
| 0111 | | |
| 1000 | | |
| 1001 | | |
| 1010 | | |
| 1011 | | |
| 1100 | | |
| 1101 | | |
| 1110 | | |
| 1111 | | |

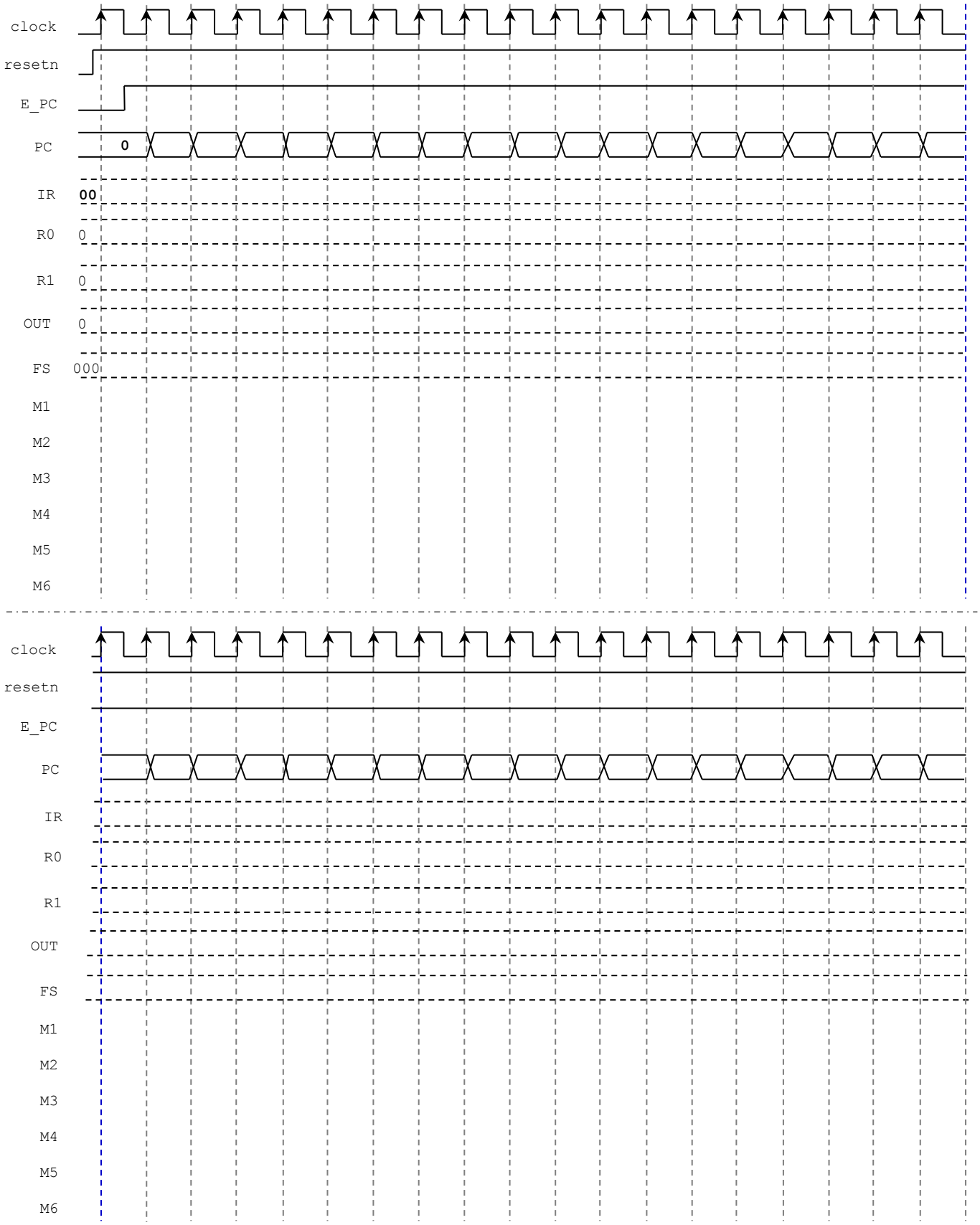

✓ Complete the timing diagram for the execution of the previous program. Use unsigned decimal values for R0, R1, OUT, and PC. Specify IR in hexadecimal. (18 pts)
IM: Array of registers. In this case, when reading, output data appears as soon as address is ready.
Assumptions: the program is already in IM. Also: `sclr_PC=0, IM_WE=0, stop_ID=0`.

## PROBLEM 2 (18 PTS)

- "**Simple Computer**": 8 registers, 64-word Instruction Memory (IM), 16 bits per instruction (see Notes – Unit 6).
  - ✓ For each of the following instructions, indicate the bits for the instruction fields (if they do not apply, write 'NA'), and the instruction memory contents (if some bits are unused, you can assign 0's). (8 pts)

| Address | Instruction | OPCODE | DR | SA | SB | OP | AD | Instruction Memory contents |
|---|---|---|---|---|---|---|---|---|
| 0 | `LDI R0,5` | | | | | | | |
| 1 | `LDI R3,4` | | | | | | | |
| 2 | `LDI R2,7` | | | | | | | |
| 3 | `SUB R7,R3,R0` | | | | | | | |
| 4 | `ADI R5,R7,7` | | | | | | | |
| 5 | `ST R3,R5` | | | | | | | |
| 6 | `XOR R0,R5,R2` | | | | | | | |
| 7 | `LD R6, R3` | | | | | | | |
| 8 | `BRN R7,-5` | | | | | | | |
| 9 | `SHL R7,R2` | | | | | | | |
| 10 | `JMP R2` | | | | | | | |

  - ✓ Emulate the execution of the program by completing the state of the registers (use hexadecimal values) after the instruction pointed by PC is executed. Then, complete the PC (use binary values) of the next instruction. Complete it until the JMP instruction is reached (execute this instruction as well). (10 pts)

| PC | R0 | R2 | R3 | R5 | R6 | R7 |
|---|---|---|---|---|---|---|
| 000000 | | | | | | |
| | | | | | | |
| | | | | | | |
| | | | | | | |
| | | | | | | |
| | | | | | | |
| | | | | | | |
| | | | | | | |
| | | | | | | |
| | | | | | | |
| | | | | | | |
| | | | | | | |
| | | | | | | |
| | | | | | | |
| | | | | | | |
| | | | | | | |
| | | | | | | |

## PROBLEM 3 (17 PTS)

- "**Simple Computer**": 8 registers, 64-word IM, 16 bits per instruction (see Notes - Unit 6)
  - ✓ Write an assembly program that stores numbers from 37 down to 25 in Data Memory (DM) on addresses 0 to 12. Use labels to specify any address that an instruction may jump to.
    - Note that you can only have up to 64 instructions.
    - The ALU treats data as signed numbers. Thus, data on the registers (R0 – R7) and Data Memory (16 bits) is signed.
  - ✓ Provide the contents of the Instruction Memory (IM) and its addresses.

| address | DM |
|---|---|
| 000000 | 25 |
| 000001 | 24 |
| 000010 | 23 |
| 000011 | 22 |
| 000100 | 21 |
| 000101 | 20 |
| 000110 | 1F |
| 000111 | 1E |
| 001000 | 1D |
| 001001 | 1C |
| 001010 | 1B |
| 001011 | 1A |
| 001100 | 19 |
| ... | |

# PROBLEM 4 (20 PTS)

- "**PicoBlaze MicroProcessor**": 16 registers, 1024-word Instruction Memory, 18 bits per instruction (see Notes – Unit 6).
  - ✓ Emulate the execution of this program by completing the state of the registers (hexadecimal values) and the status flags (C, Z) after the instruction pointed by PC is executed. Then, complete the PC (hexadecimal values) of the next instruction and update SP (binary values). Complete it until the `jump` instruction (`003`) is reached (execute this instruction as well).

```
Address | Assembly Program
   000  | main: load s3,04
   001  |       load s4,05
   002  |       call umult
   003  |       jump main
   ...  |       ...

   067  | umult: load s5,00
   068  |        load s7,08
   069  | loop:  sr0 s4
   06A  |        jump nc, sh_p
   06B  |        add s5, s3
   06C  |  sh_p: sra s5
   06D  |        sra s6
   06E  |        sub s7,01
   06F  |        jump nz, loop
   070  |        return
   ...  |        ...
```

| PC | SP | s3 | s4 | s5 | s6 | s7 | C | Z |
|---|---|---|---|---|---|---|---|---|
| | | | | | | | | |
| | | | | | | | | |
| | | | | | | | | |
| | | | | | | | | |
| | | | | | | | | |
| | | | | | | | | |
| | | | | | | | | |
| | | | | | | | | |
| | | | | | | | | |
| | | | | | | | | |
| | | | | | | | | |
| | | | | | | | | |
| | | | | | | | | |
| | | | | | | | | |
| | | | | | | | | |
| | | | | | | | | |
| | | | | | | | | |
| | | | | | | | | |
| | | | | | | | | |
| | | | | | | | | |
| | | | | | | | | |
| | | | | | | | | |
| | | | | | | | | |
| | | | | | | | | |
| | | | | | | | | |
| | | | | | | | | |
| | | | | | | | | |
| | | | | | | | | |

| | | | | | | | | |
|---|---|---|---|---|---|---|---|---|
| | | | | | | | | |
| | | | | | | | | |
| | | | | | | | | |
| | | | | | | | | |
| | | | | | | | | |
| | | | | | | | | |
| | | | | | | | | |
| | | | | | | | | |
| | | | | | | | | |
| | | | | | | | | |
| | | | | | | | | |
| | | | | | | | | |
| | | | | | | | | |
| | | | | | | | | |
| | | | | | | | | |
| | | | | | | | | |
| | | | | | | | | |
| | | | | | | | | |
| | | | | | | | | |
| | | | | | | | | |
| | | | | | | | | |
| | | | | | | | | |
| | | | | | | | | |
| | | | | | | | | |
| | | | | | | | | |
| | | | | | | | | |
| | | | | | | | | |
| | | | | | | | | |
| | | | | | | | | |
| | | | | | | | | |
| | | | | | | | | |

## PROBLEM 5 (15 PTS)

- Attach a printout of your Project Status Report (no more than 3 pages, single-spaced, 2 columns). This report should contain the current status of the project, including more details about the design and its components. You **MUST** use the provided template (`Final Project – Report Template.docx`).